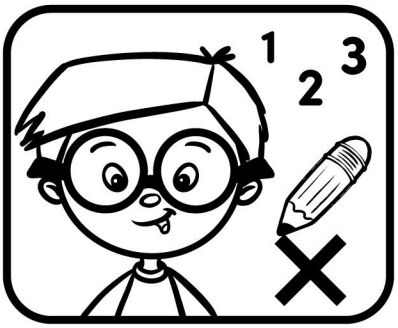

Prénom:

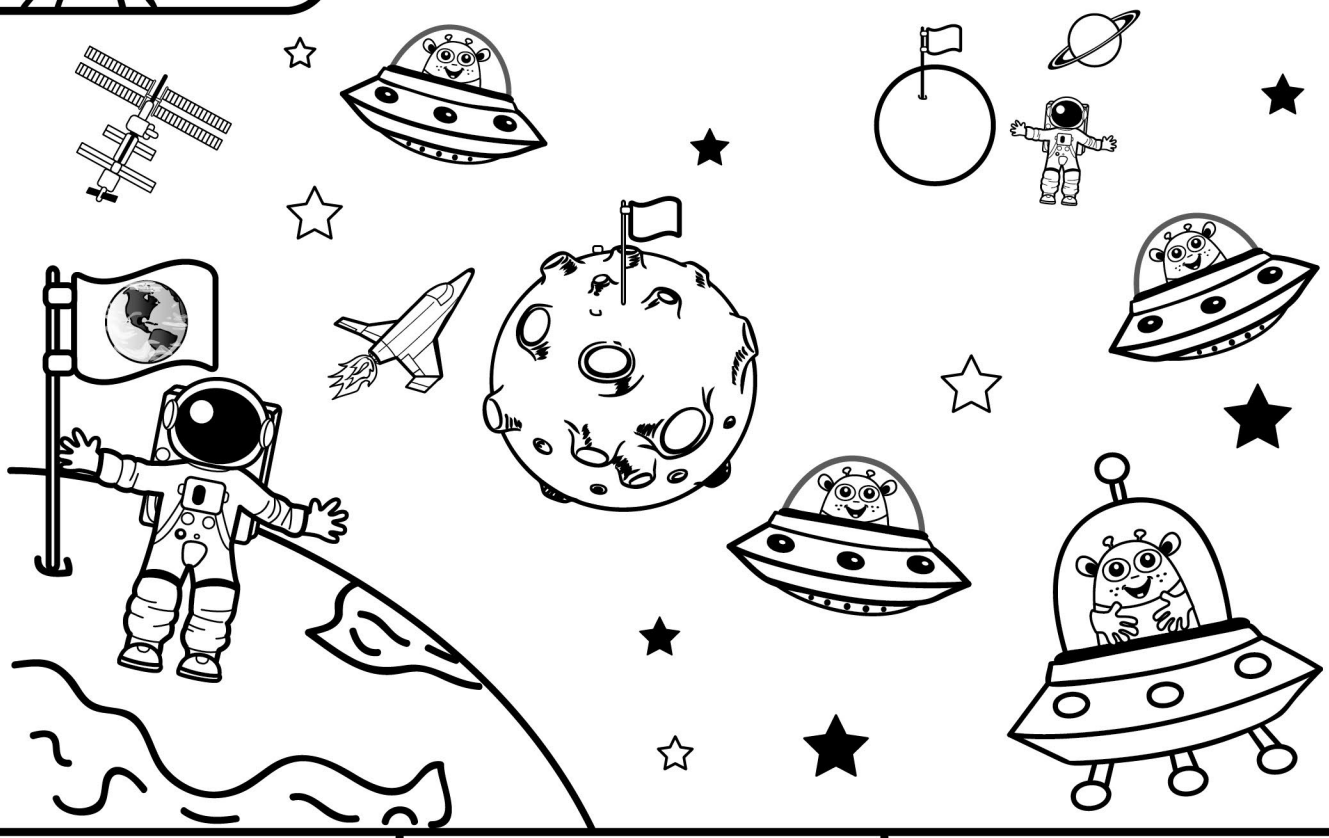

Trouve les éléments dans le dessin.

Compte-les et fais un X sur le bon chiffre.

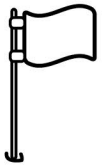	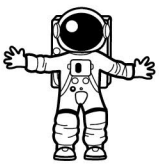	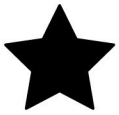
1 2 3 4 5	1 2 3 4 5	1 2 3 4 5
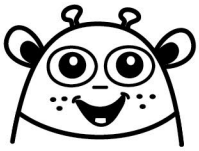	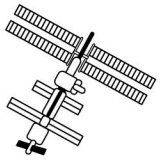	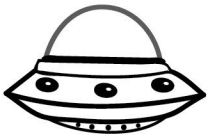
1 2 3 4 5	1 2 3 4 5	1 2 3 4 5

Illustrations: ©Amélie Pepin — www.ameliepepin.com