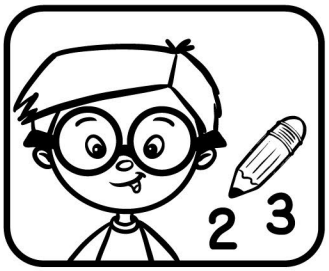


Name:

**Complete** the table.

| Geometric solid | composition (geometric shapes) | number of faces | number of vertices | number of edges |
|---|---|---|---|---|
| 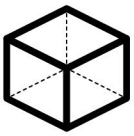 cube | 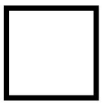 | | | |
| 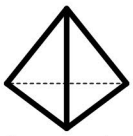 triangular pyramid | 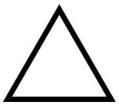 | | | |
| 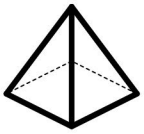 square pyramid | 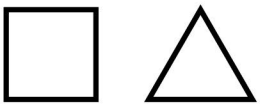 | | | |
| 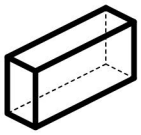 rectangular prism | 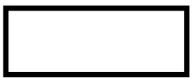 | | | |
| 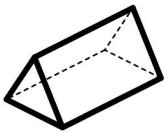 triangular prism | 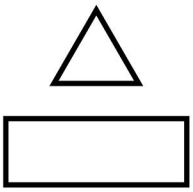 | | | |
| 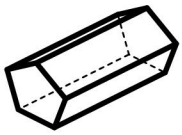 pentagonal prism | 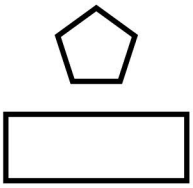 | | | |

Illustrations: ©Amélie Pepin — www.ameliepepin.com