Nom:

Quart, tiers et demi

1. La nourriture ci-dessous est divisée en parties égales.
   Écris la fraction représentée par la partie noire.

a) 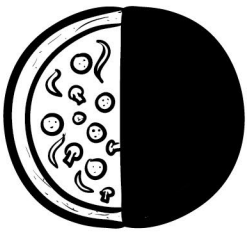

b) 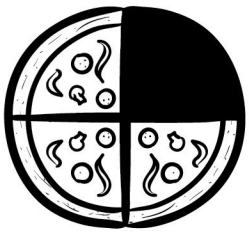

c) 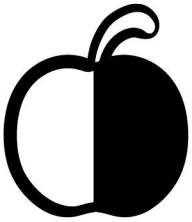

d) 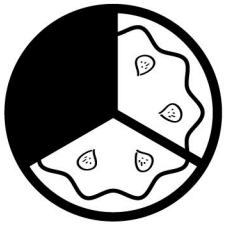

e) 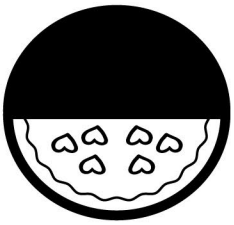

f) 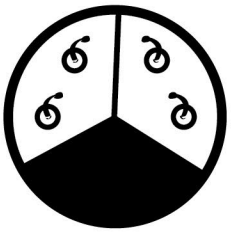

g) 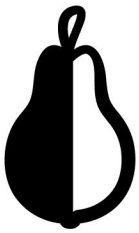

h) 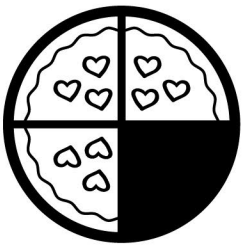

i) 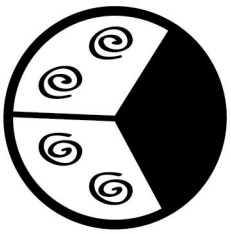

2. **Colorie** la partie représentant chaque fraction.

a) $\frac{1}{4}$ 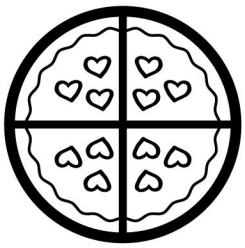

b) $\frac{1}{2}$ 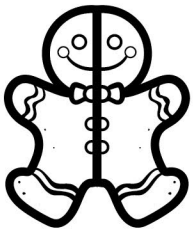

c) $\frac{1}{3}$ 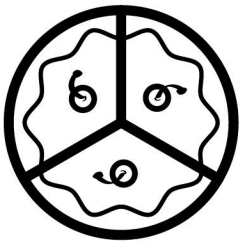

d) $\frac{1}{2}$ 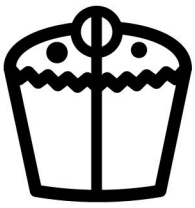

e) $\frac{1}{4}$ 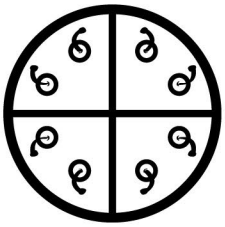

f) $\frac{1}{2}$ 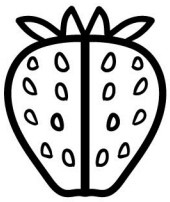

Illustrations: ©Amélie Pepin — www.ameliepepin.com