Nom:

Complète les équations suivantes.

a) [ ] + [ ] = [ ]

2 [ ] [ ]

b) [ ] + [ ] = [ ]

[ ] 1 [ ]

c) [ ] + [ ] = [ ]

[ ] 2 [ ]

d) [ ] + [ ] = [ ]

[ ] [ ] 10

e) [ ] + [ ] = [ ]

3 [ ] [ ]