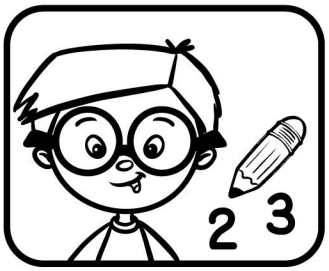

Prénom:

Complète le tableau suivant.

nom du solide	**composition** (figures planes)	**nombre de faces**	**nombre de sommets**	**nombre d'arêtes**
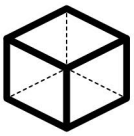 cube	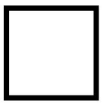			
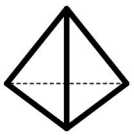 pyramide à base triangulaire	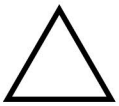			
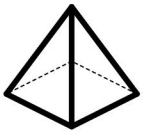 pyramide à base carrée	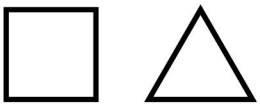			
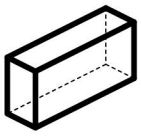 prisme à base rectangulaire	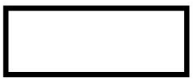			
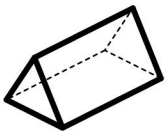 prisme à base triangulaire	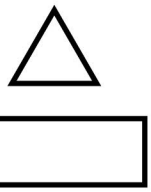			
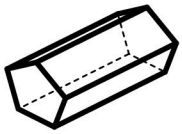 prisme à base pentagonale	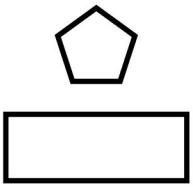			

Illustrations: ©Amélie Pepin — www.ameliepepin.com