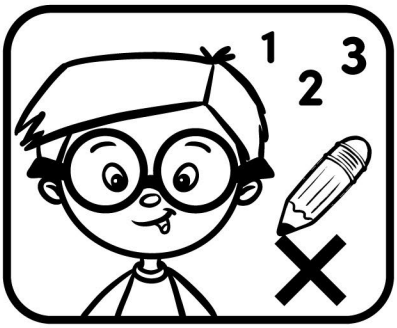

Prénom:

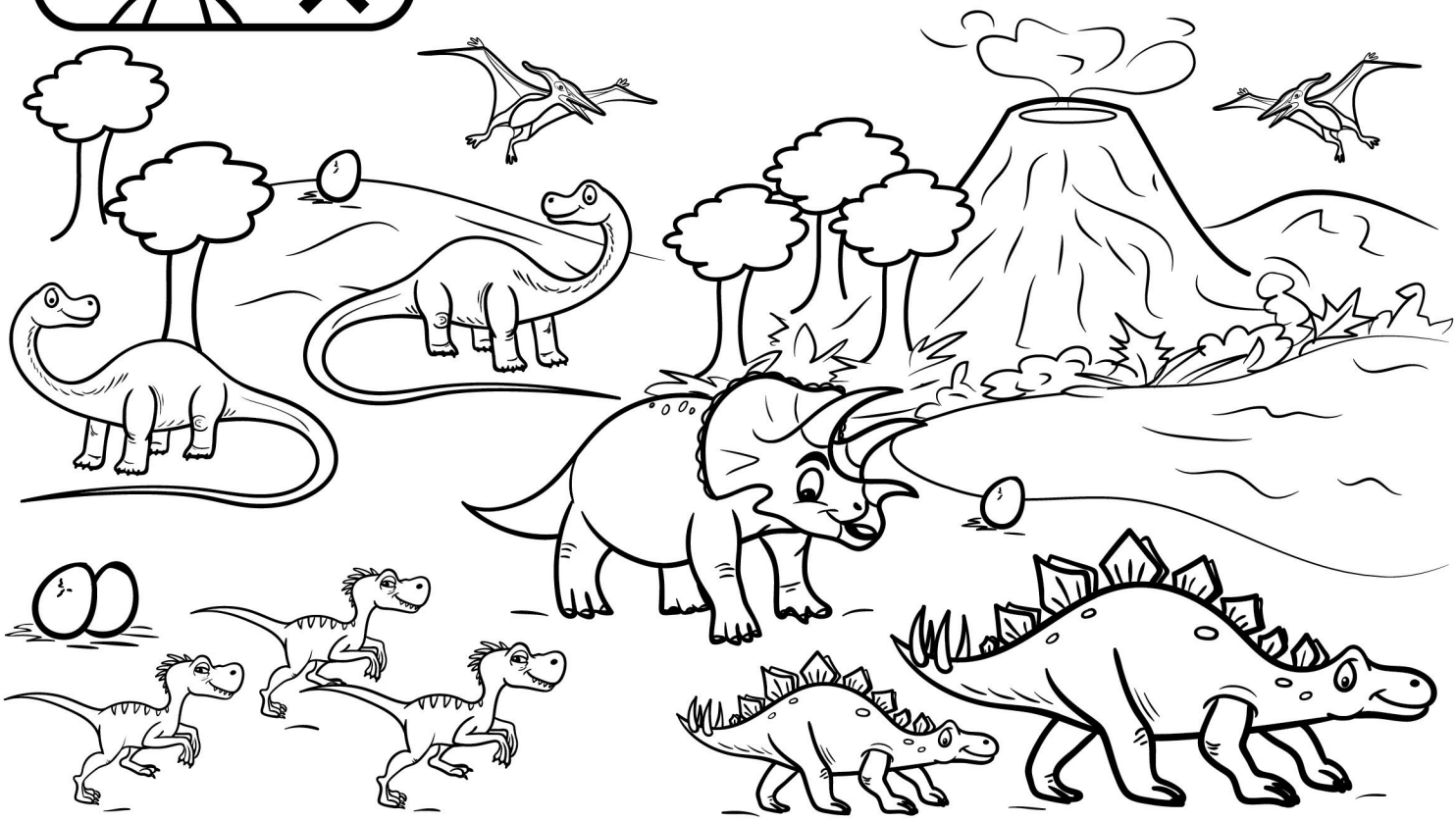

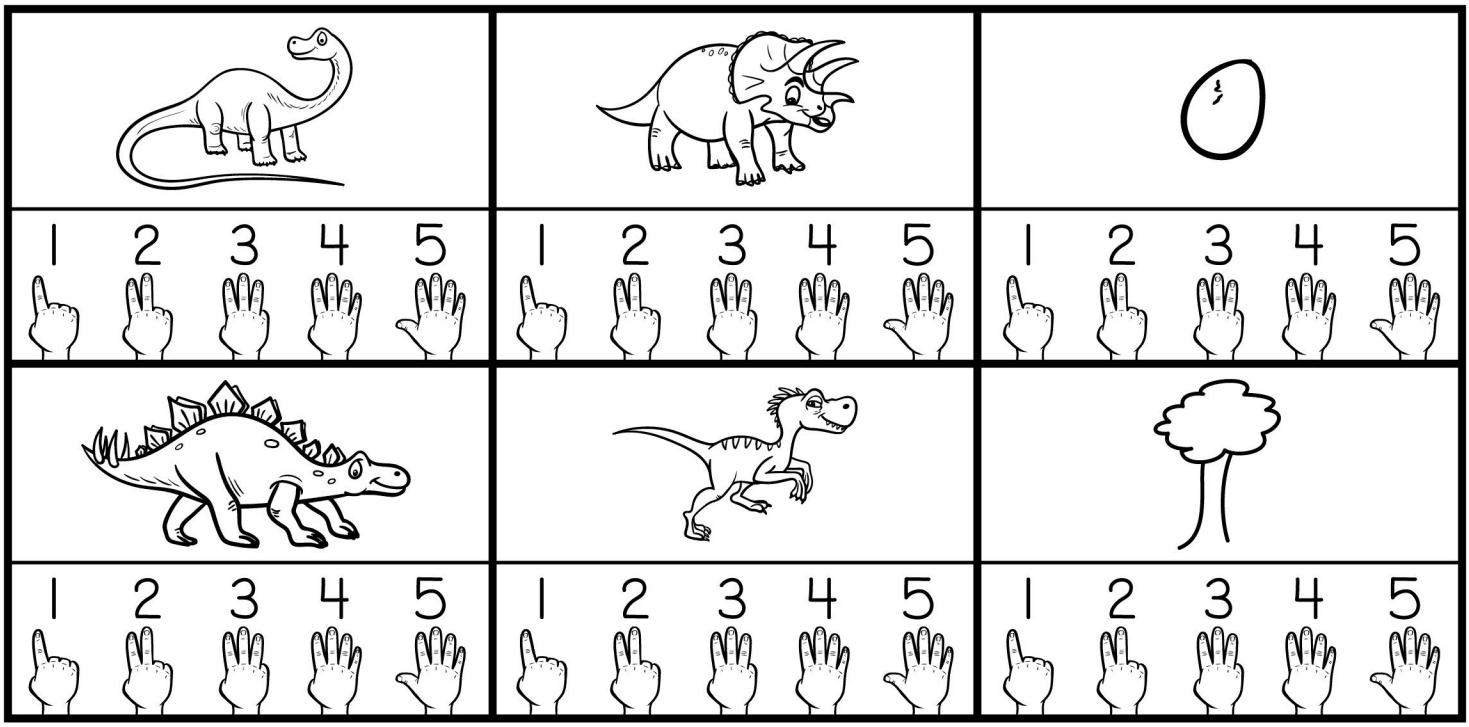

Trouve les éléments dans le dessin.

Compte-les et fais un X sur le bon chiffre.

Illustrations: ©Amélie Pepin — www.ameliepepin.com