2e année

Nom _____

Centaines, dizaines et unités

Quel nombre représente les dessins suivants:

Exemple:

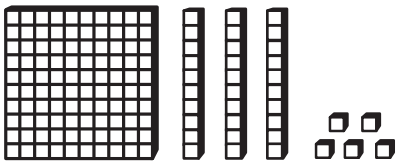

c	d	u
1	3	5

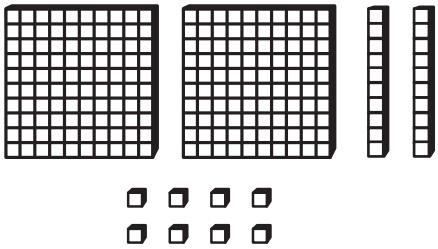

c	d	u

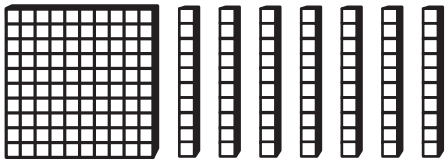

c	d	u

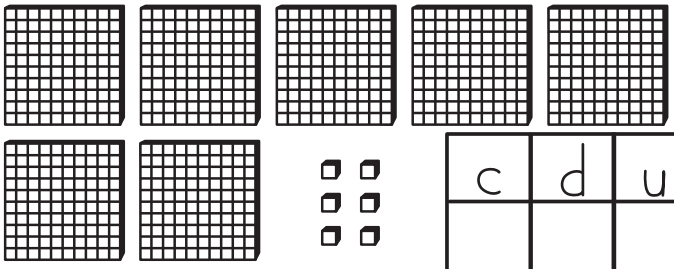

c	d	u

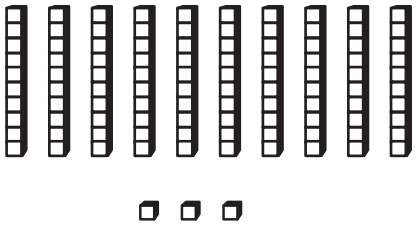

c	d	u

Représente les nombres suivants:

c	d	u
1	3	1

c	d	u
4	0	0

c	d	u
2	6	8

c	d	u
3	2	5

Document par Amélie Pepin — http://www.ameliepepin.com/Scolaire