Nom _____

1. Combien d'argent y a-t-il dans chaque sac?

a)

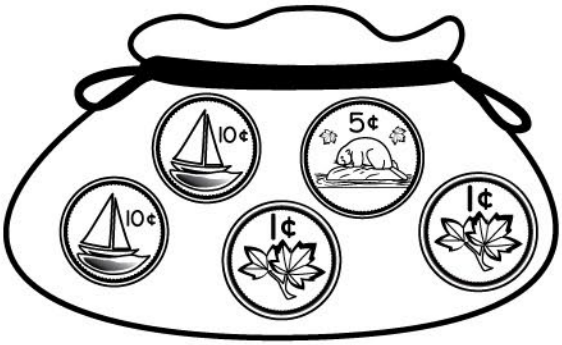

Réponse: _____

b)

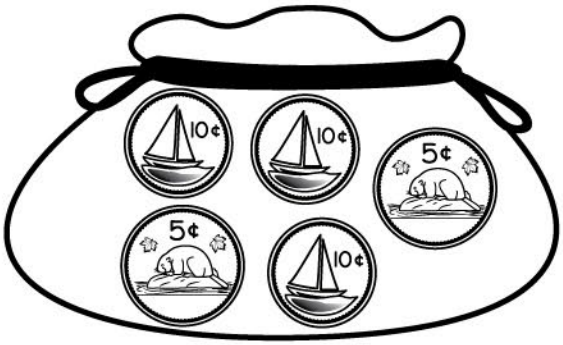

Réponse: _____

2. Dessine la pièce de monnaie manquante dans chaque ensemble pour qu'il y ait toujours **la somme de 1$**.

a)

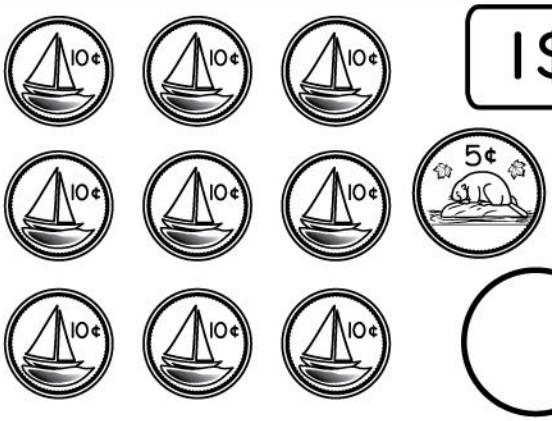

1$

b)

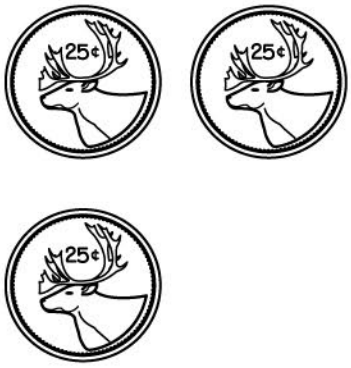

1$

c)

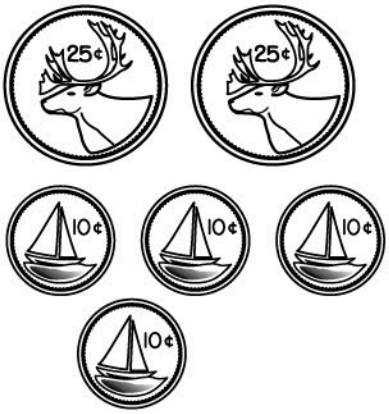

1$

d)

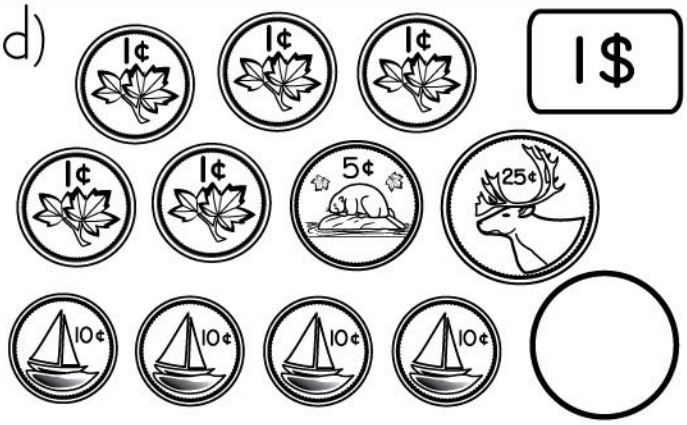

1$

Nom _____

1. Combien d'argent y a-t-il dans chaque ensemble?

a)

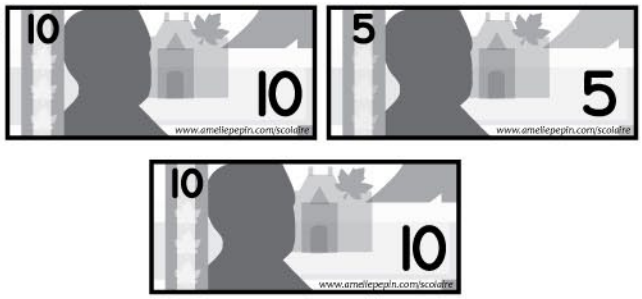

Réponse: _____

b)

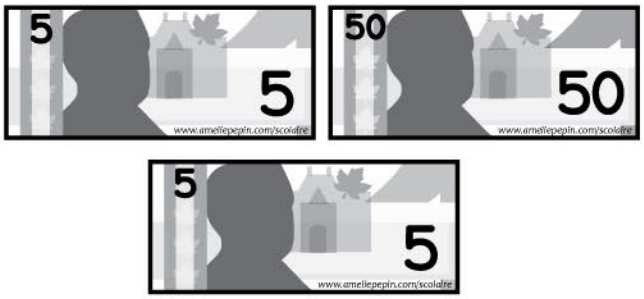

Réponse: _____

2. Dessine le billet manquant dans chaque ensemble pour qu'il y ait toujours **la somme de 100$**.

a)

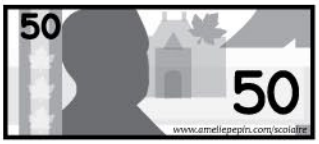

100$

b)

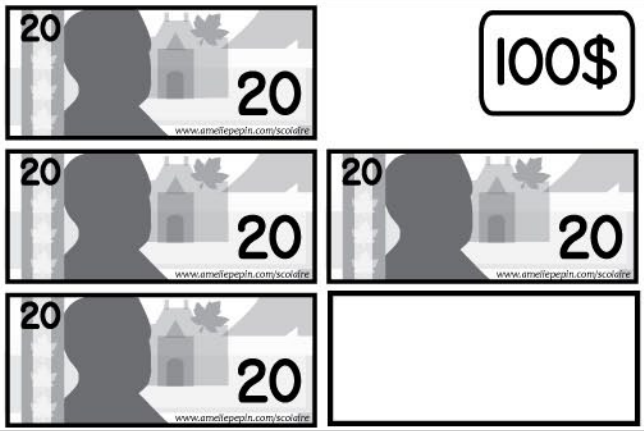

100$

c)

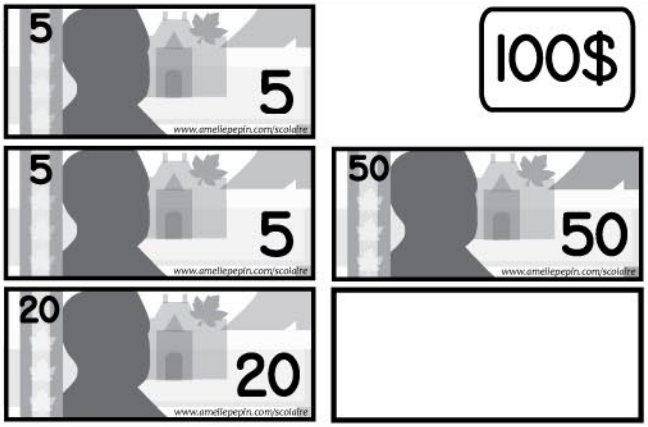

100$

d)

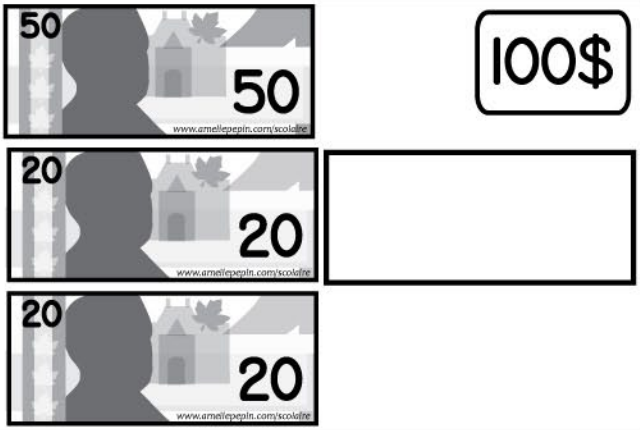

100$