Prénom _____

2 Dessine le nombre de cercles demandé sur les ailes de chaque coccinelle.

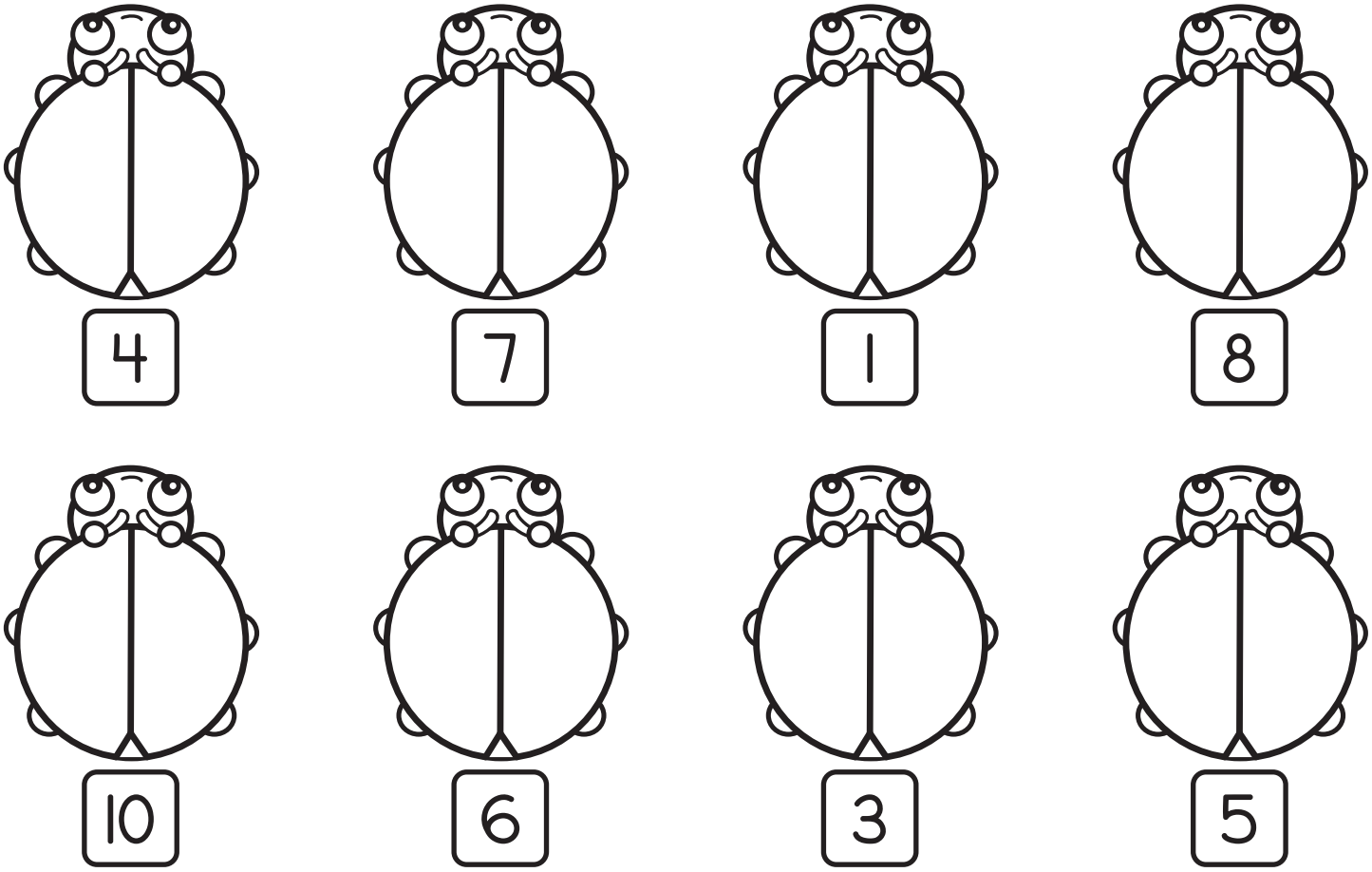

2 Écris le nombre de cercles qu'il y a sur chaque coccinelle.

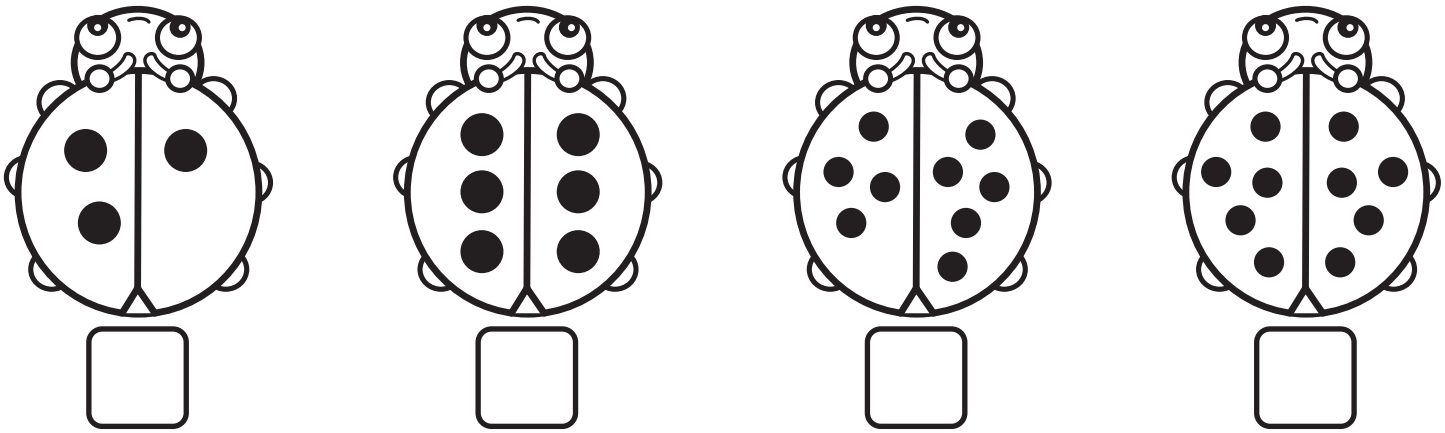