Name:

Complete the following equations.

a) 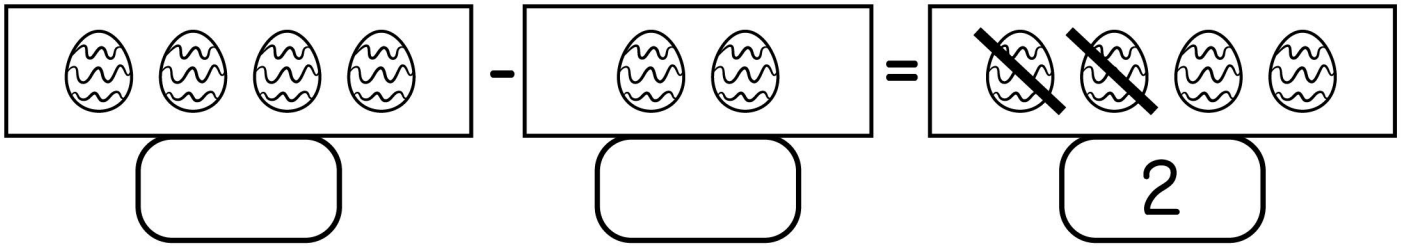

b) 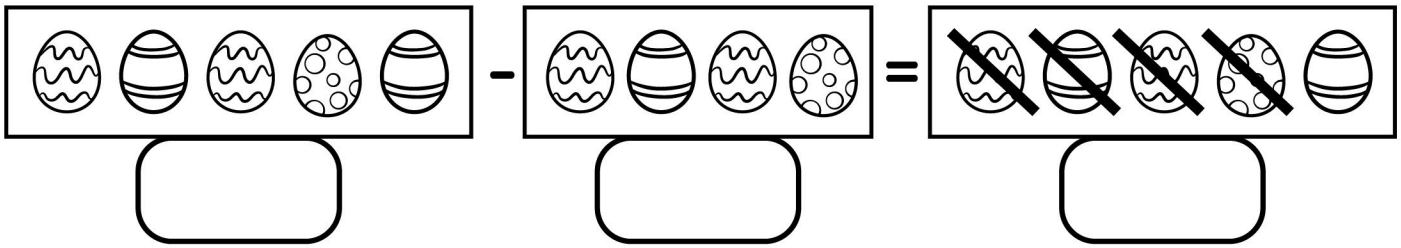

c) 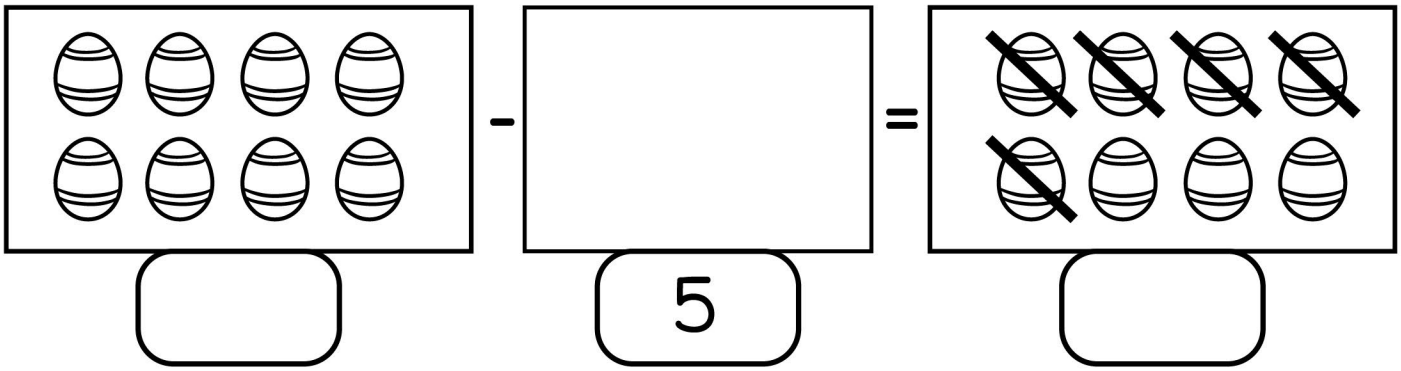

d) 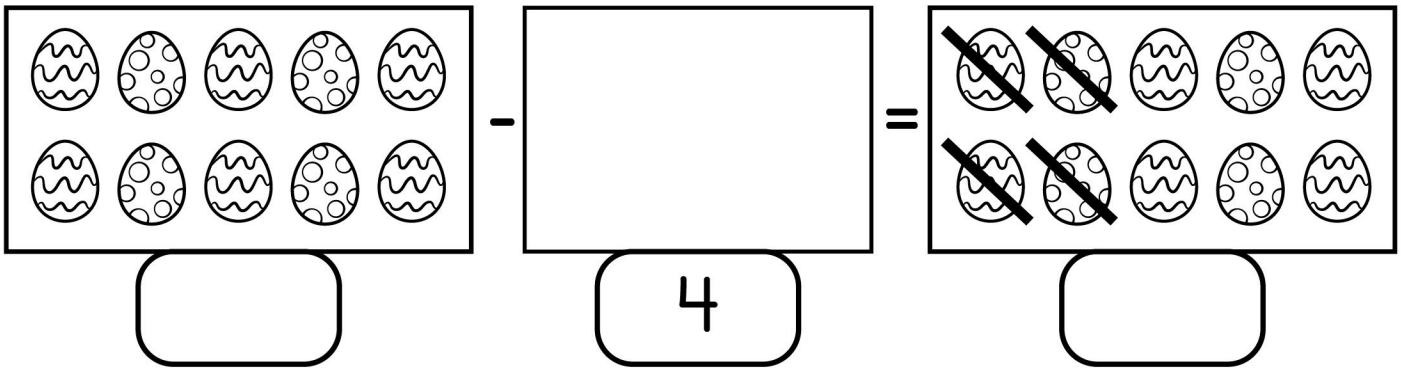

e) 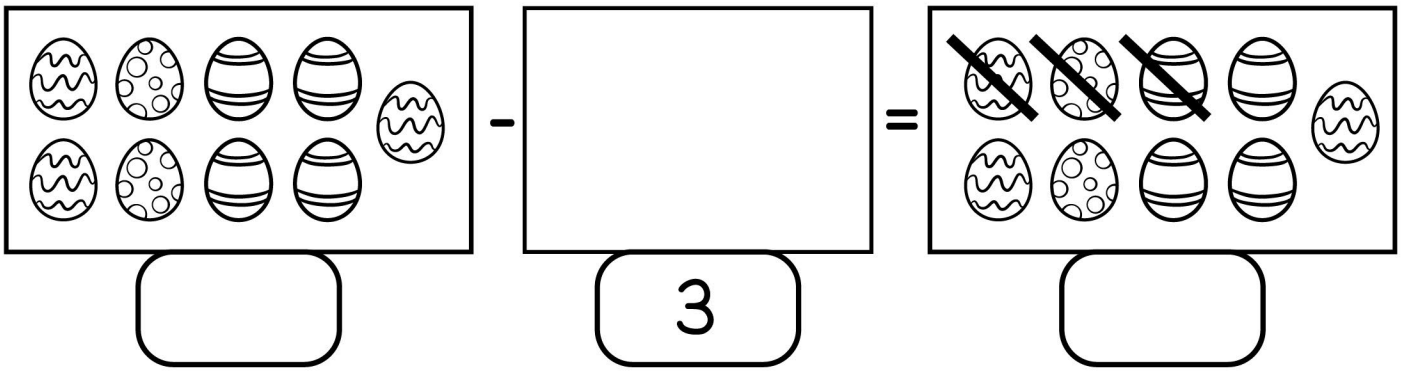