Name:

The Measuring Cup

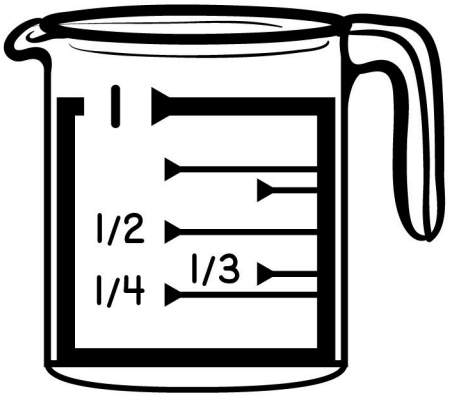

Look at the measuring cup on the right.
Then **complete** the equations below.

a)

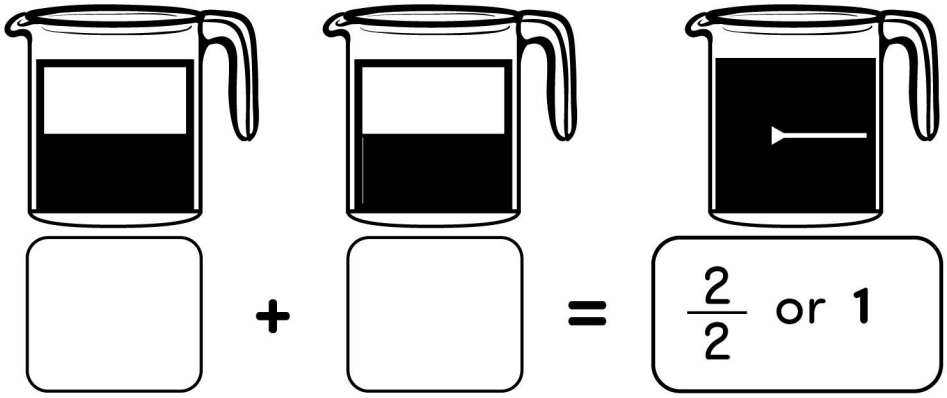

The cup is divided into **two** equal parts.

b)

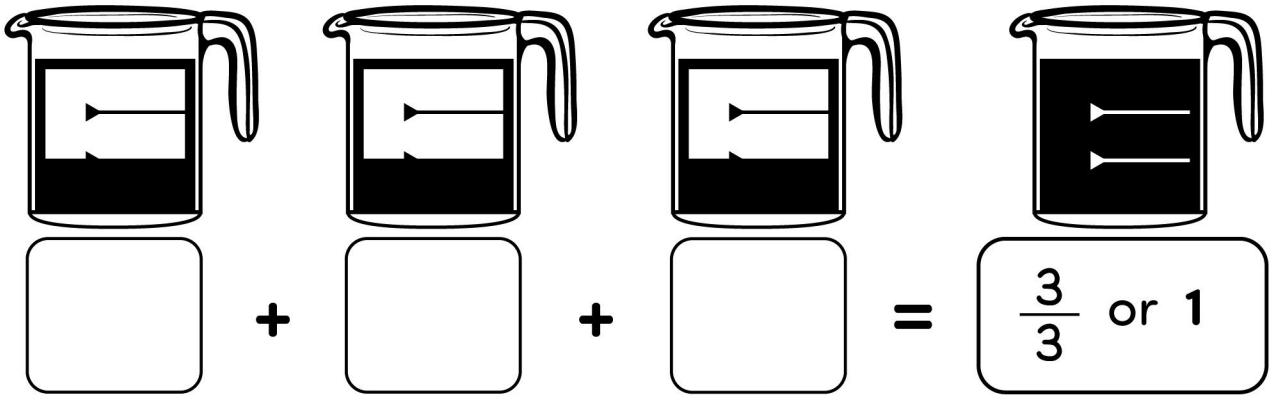

The cup is divided into **three** equal parts.

c)

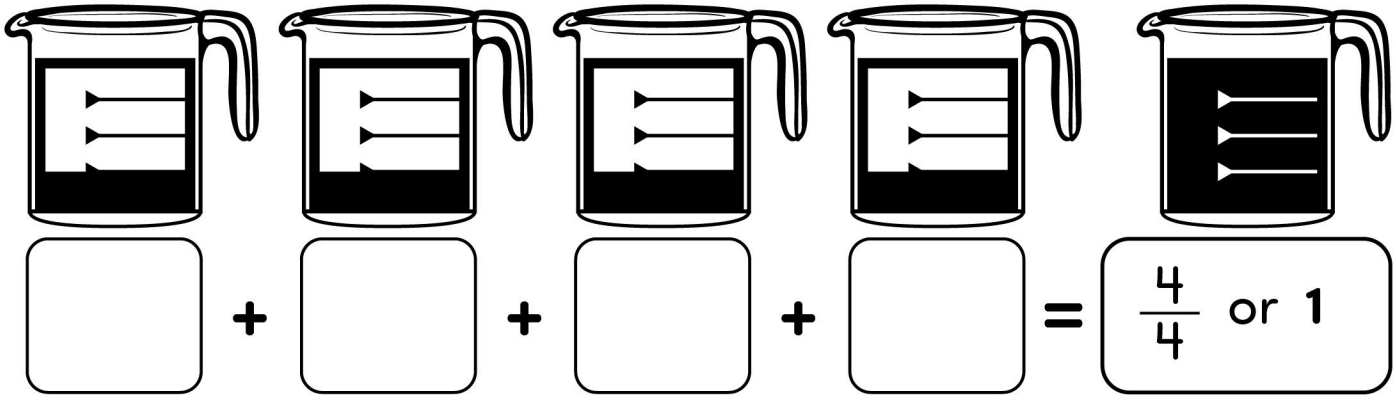

The cup is divided into **four** equal parts.

Illustrations: ©Amélie Pepin — www.ameliepepin.com