Name:

Quarter, third and half

1. **Write** the fraction representing the black portion.

a) 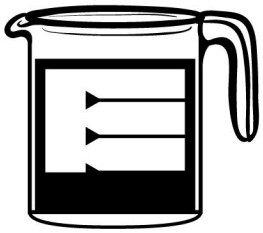

b) 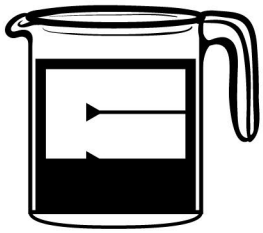

c) 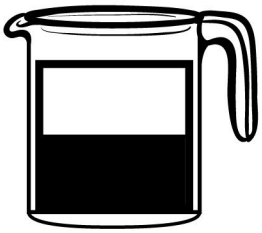

2. The food below is divided into equal parts.
   Write the fraction representing the black portion.

a) 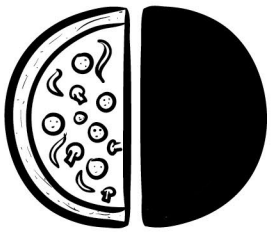

b) 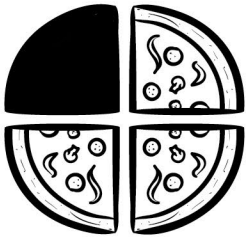

c) 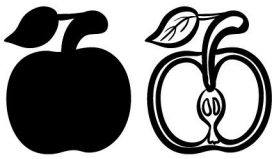

d) 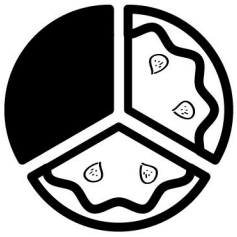

e) 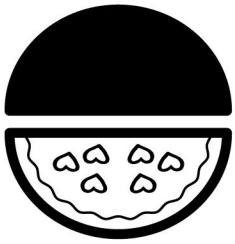

f) 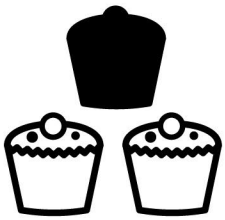

3. **Color** the parts of the food that represent each fraction.

a) $\frac{1}{4}$ 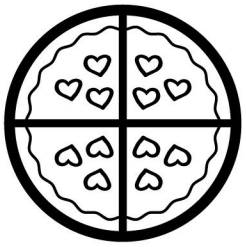

b) $\frac{1}{2}$ 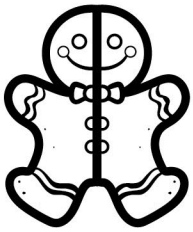

c) $\frac{1}{3}$ 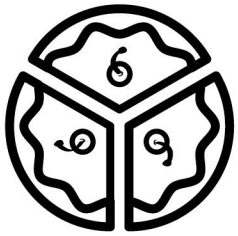

d) $\frac{1}{3}$ 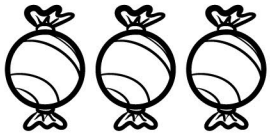

e) $\frac{1}{4}$ 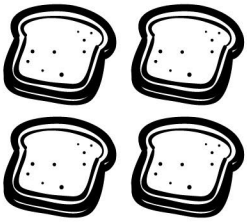

f) $\frac{1}{2}$ 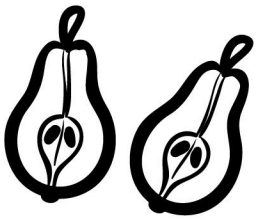

Illustrations: ©Amélie Pepin — www.ameliepepin.com