Name:

Complete the following equations.

a) 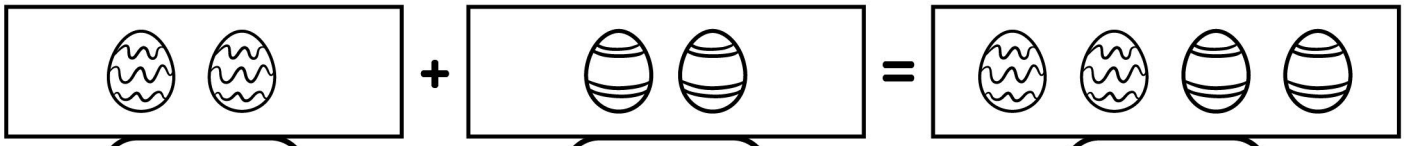

2 + ___ = ___

b) 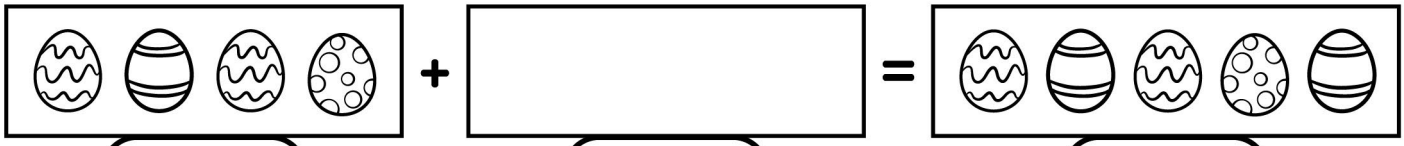

___ + 1 = ___

c) 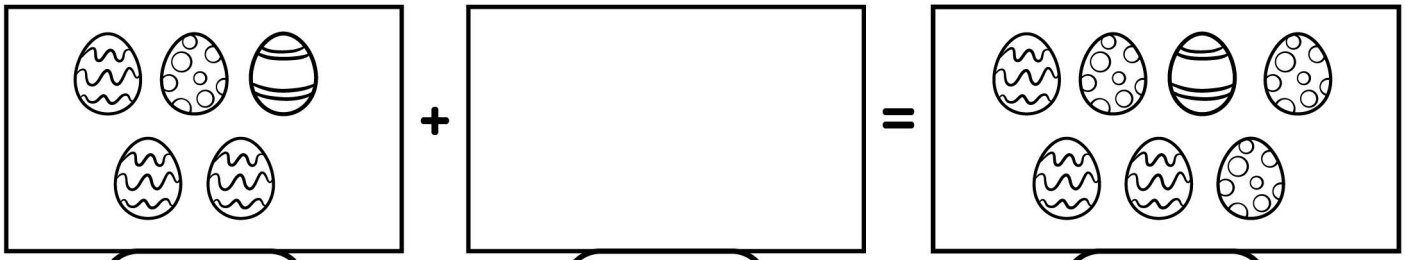

___ + 2 = ___

d) 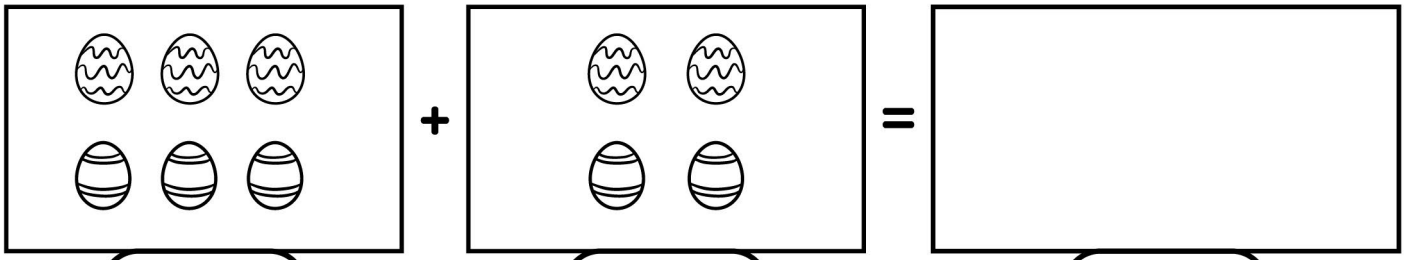

___ + ___ = 10

e) 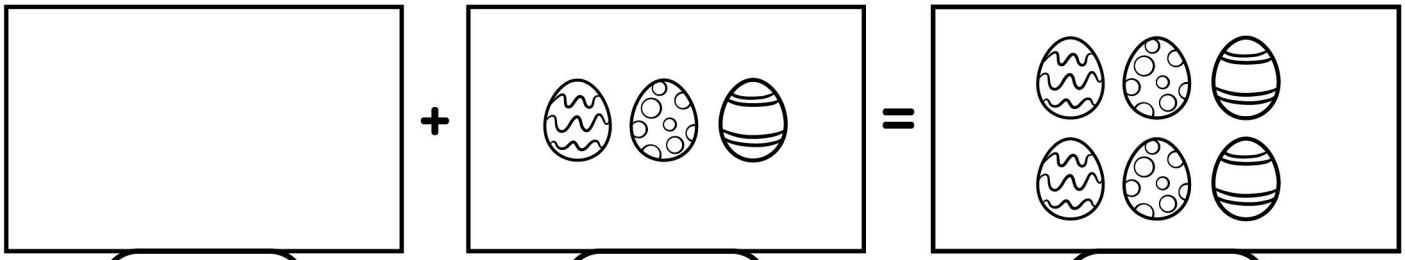

3 + ___ = ___